Name

Tens and ones

Shade a group of ten circles. Cross out the ones. How many are there?

14	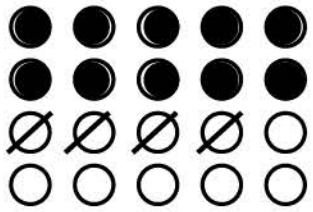
12	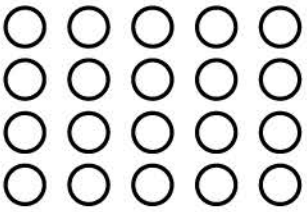
15	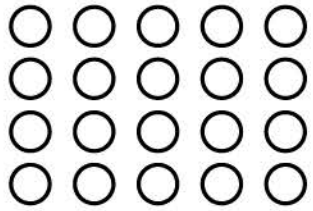
13	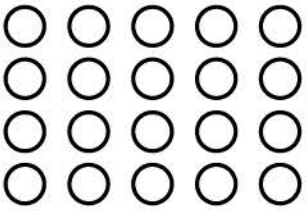
18	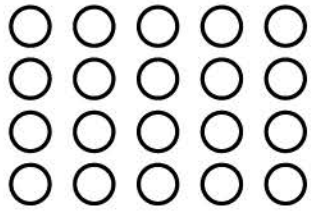
10	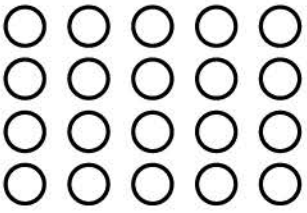
11	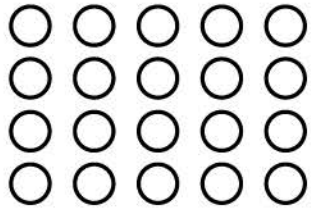
17	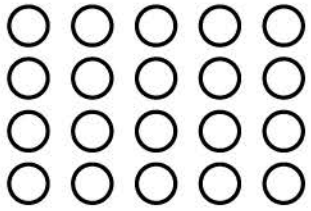